Disney PRINCESS

TIME & MONEY

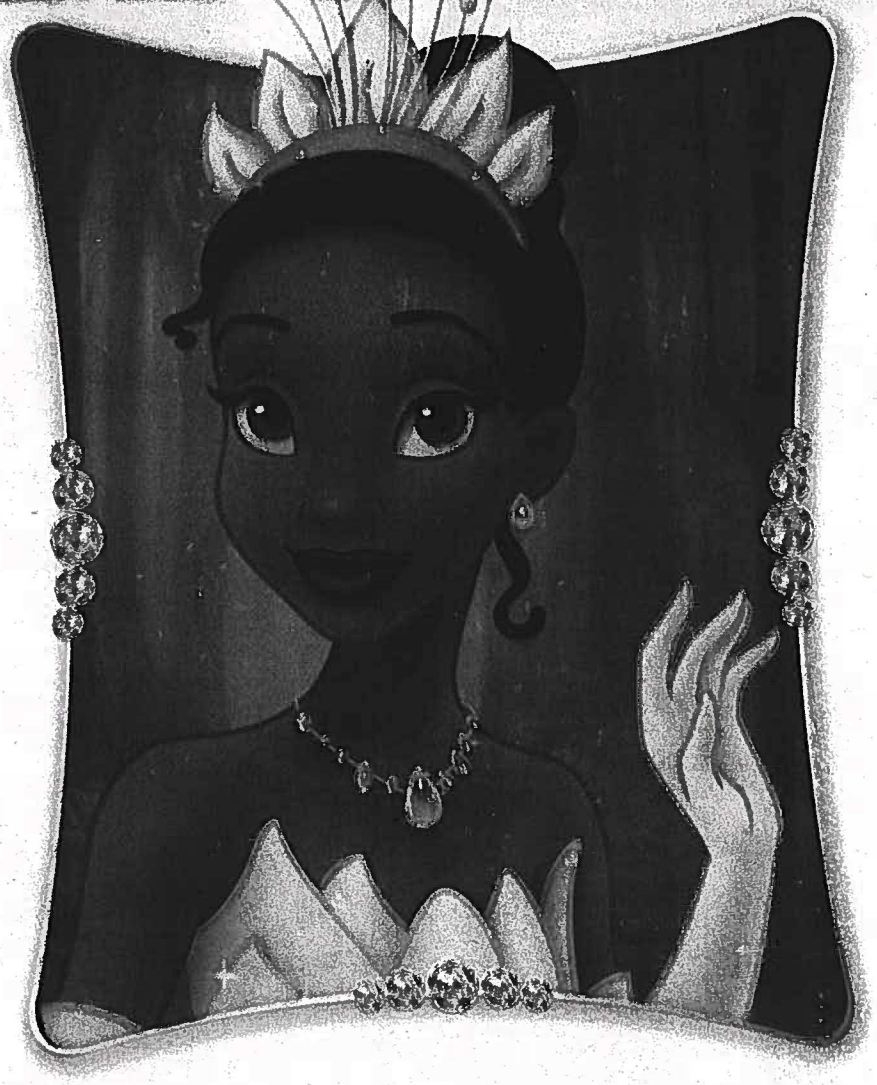

bendon

Ashland, OH 44805
bendonpub.com
1-888-5-BENDON

©2017 Disney Enterprises, Inc.

On the Hour

A clock has two hands. The short hand is the **hour** hand. The long hand is the **minute** hand.

Look at the hands of the clock. Color the hour hand **pink**. Color the minute hand **blue**.

When the hour hand points to the 12, we say **o'clock**.

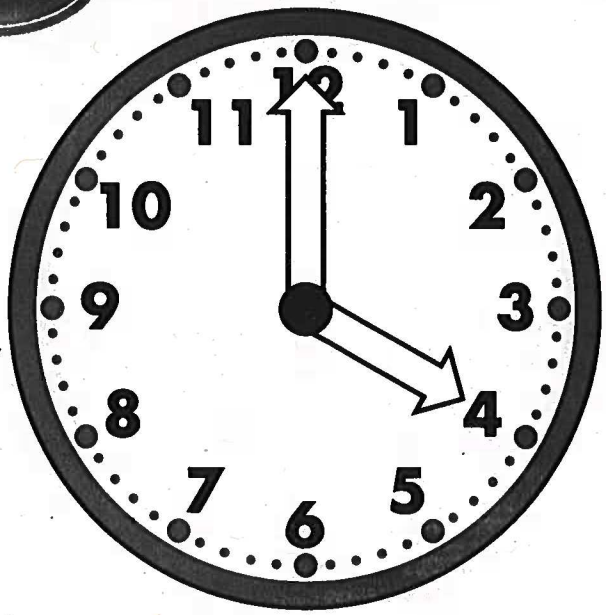

The **hour** hand is on the 4 and the **minute** hand is on the 12. It is 4 o'clock. We can also write the time as four o'clock or 4:00.

Look at the clock next to each picture. Circle the correct time.

1.

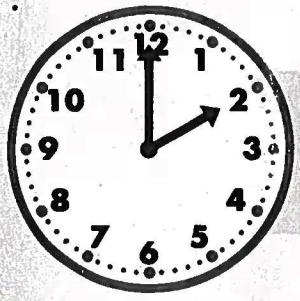

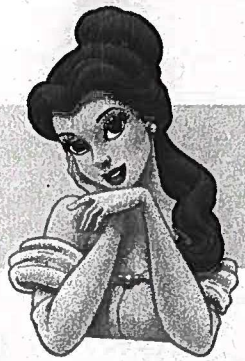

A. 3 o'clock B. 2 o'clock

2.

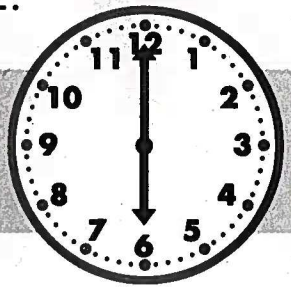

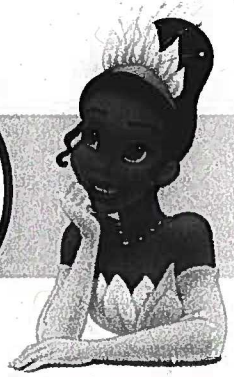

A. 12 o'clock B. 6 o'clock

3.

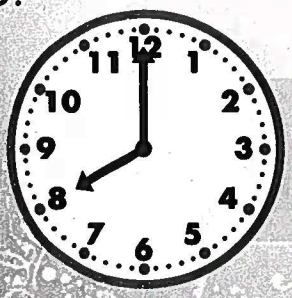

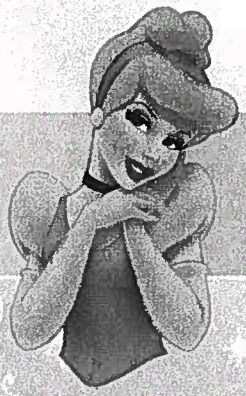

A. 8 o'clock B. 1 o'clock

4.

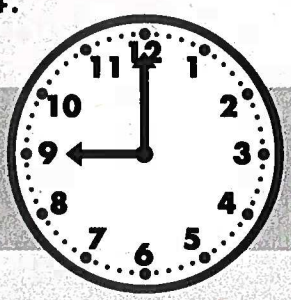

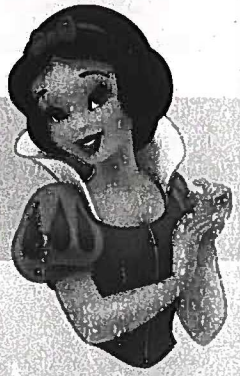

A. 9 o'clock B. 5 o'clock

© Disney

On the Hour

Read the **hour** hand first, and then read the **minute** hand.

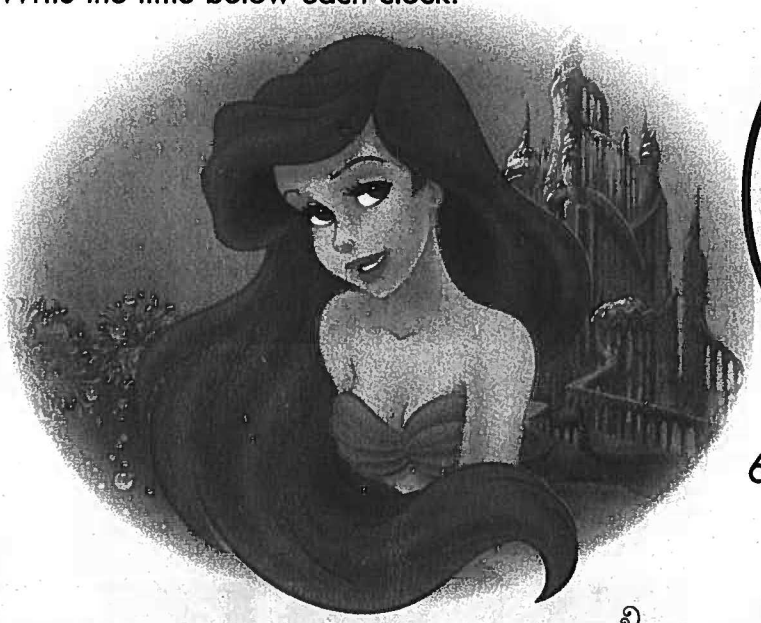

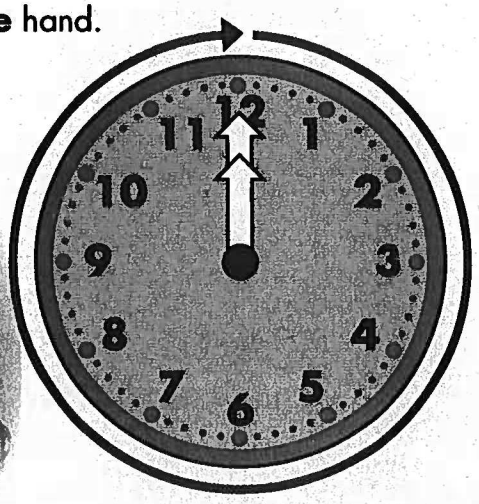

Write the time below each clock.

60 minutes make an **hour**.

Look at the clocks below. Read the **hour** hand first, then read the **minute** hand.
Write the correct time.

1.

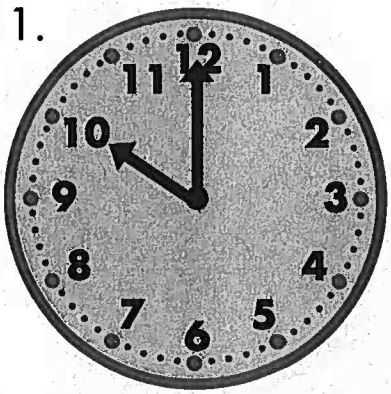

10 :00

10 o'clock

2.

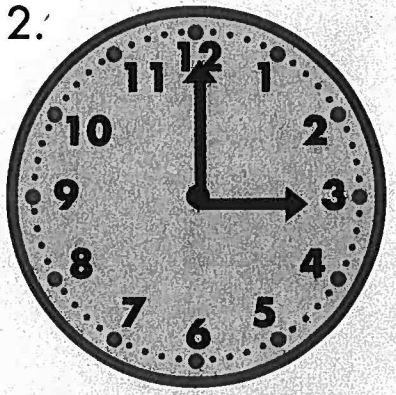

_____ :00

_____ o'clock

3.

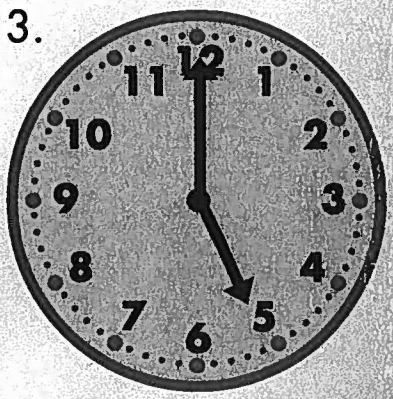

_____ :00

_____ o'clock

© Disney

Name

Memorable Moments

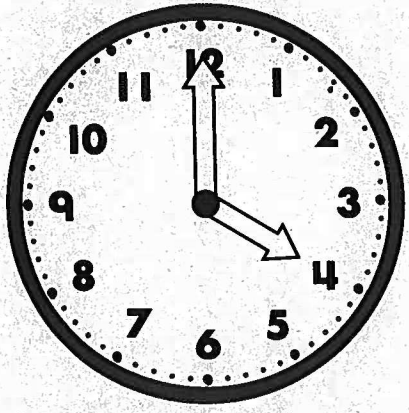

The short hand is the **hour** hand. The long hand is the **minute** hand.

Color the hour hand red. Color the minute hand green. When the hour hand points to the 4 and the minute hand points to the 12, it is **4 o'clock**. We can also write it as **four o'clock** or **4:00**.

The clock next to each picture shows when each action begins. Circle the words that tell the time.

1.

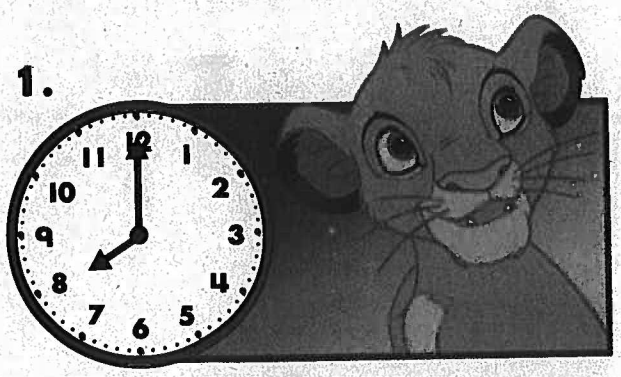

A. 8 o'clock B. 1 o'clock

2.

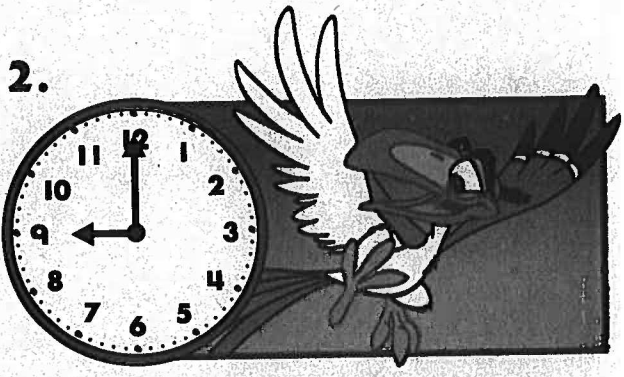

A. 5 o'clock B. 9 o'clock

3.

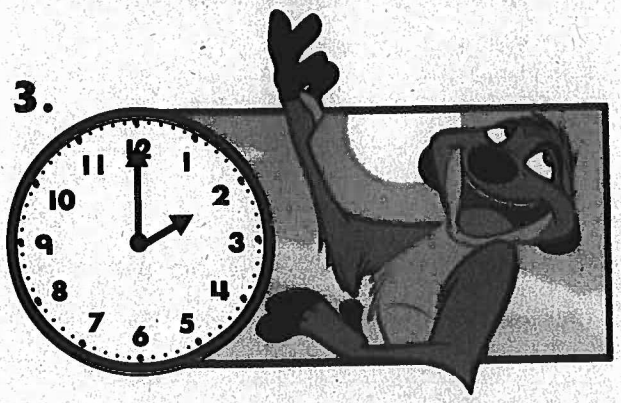

A. 2 o'clock B. 3 o'clock

4.

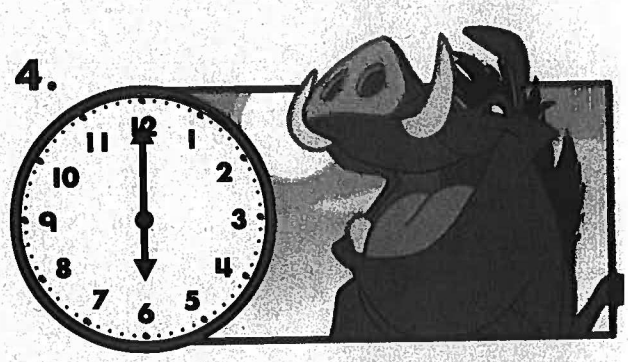

A. 6 o'clock B. 12 o'clock

Name _____

The Clock in a Croc-odile

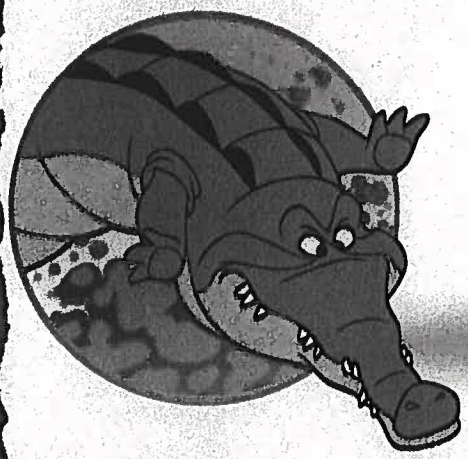

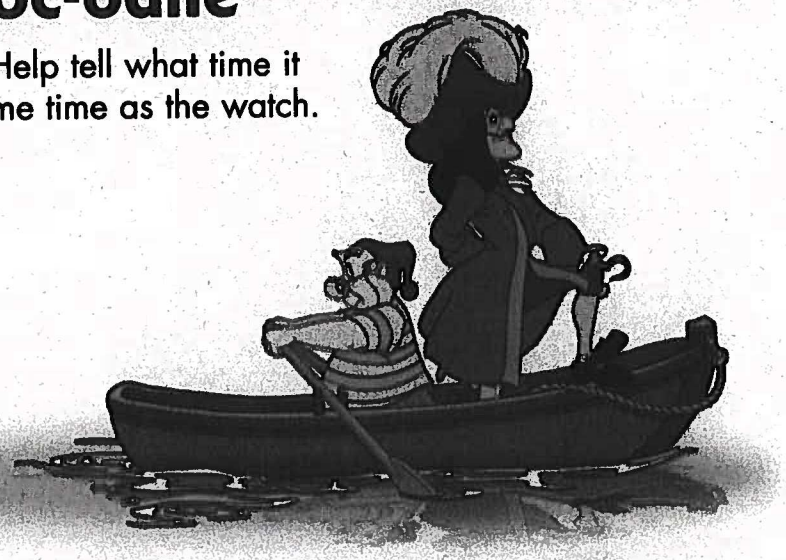

The Crocodile swallowed a clock. Help tell what time it is. Color the box that shows the same time as the watch.

1.

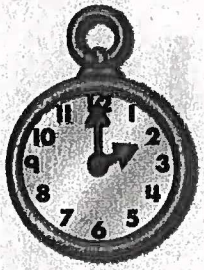

3:00	2:00
A.	B.

2.

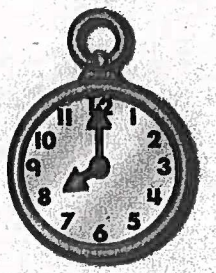

8:00	12:00
A.	B.

3..

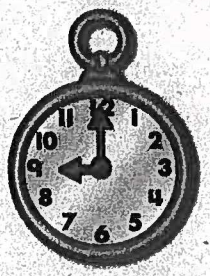

4:00	9:00
A.	B.

4.

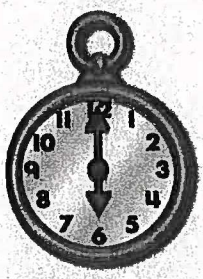

12:00	6:00
A.	B.

5.

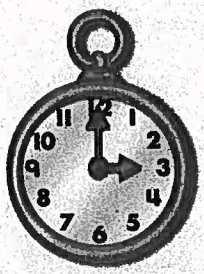

3:00	8:00
A.	B.

6.

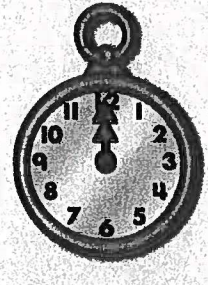

11:00	12:00
A.	B.

© Disney/Pixar

Half Past

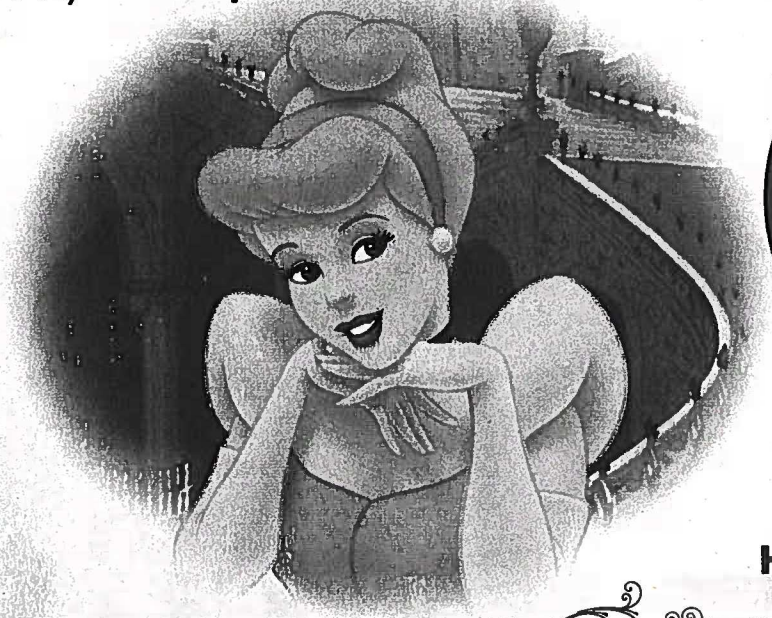

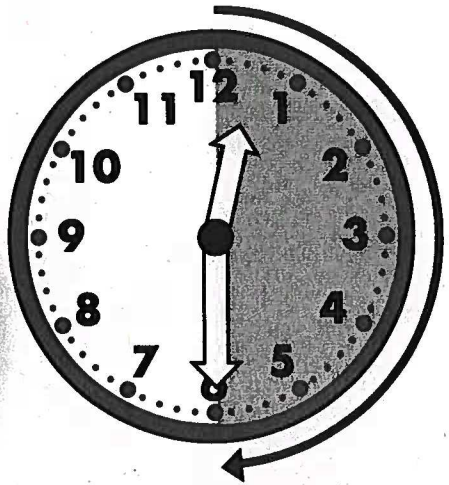

When the minute hand points to the 6, it is halfway around the clock.
We say it is **half past the hour.**

30 minutes equals
half of an hour.
Half past 12 or 12:30

Look at the clocks below. Read the **hour** hand first, then read the **minute** hand.
Write the correct time.

1.

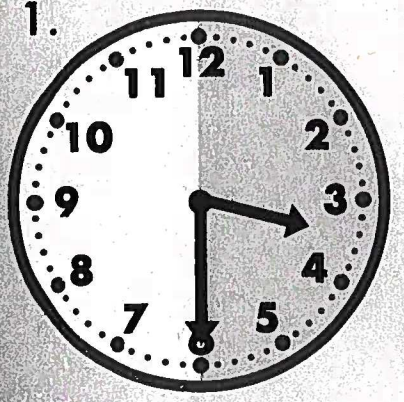

3:30

Half past 3

2.

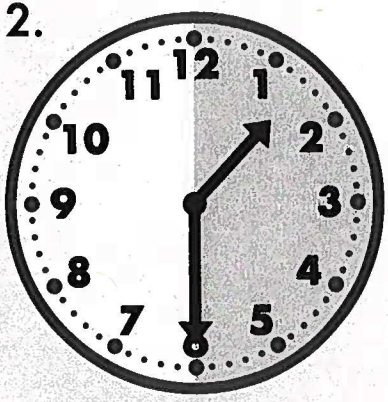

:

Half past_____

3.

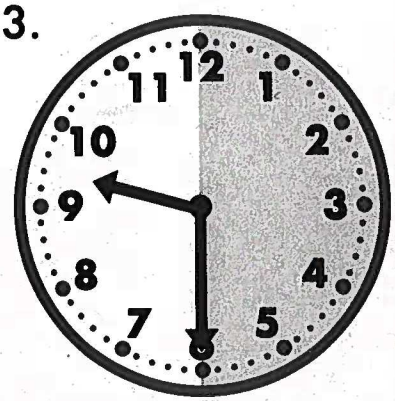

:

Half past_____

© Disney

Half Past

Read the **hour** hand first, and then read the **minute** hand.
Write the time below each clock.

1.

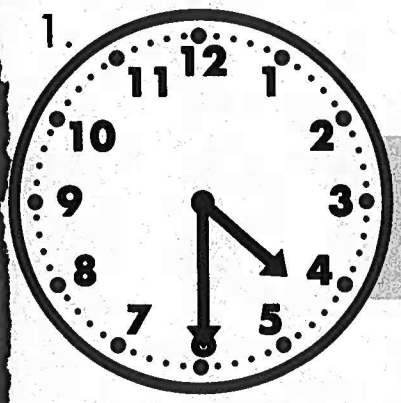

:30

Half past _____

2.

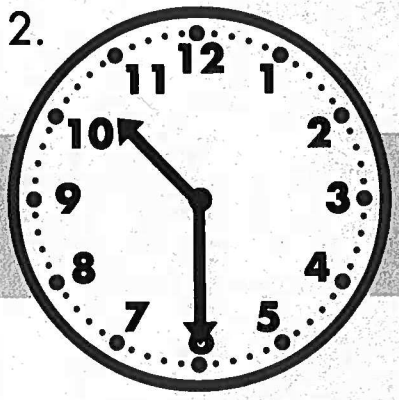

:30

Half past _____

3.

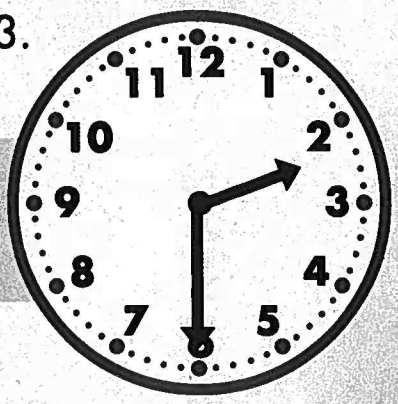

:30

Half past _____

4.

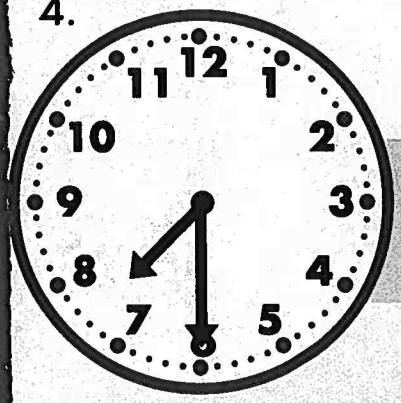

:30

Half past _____

5.

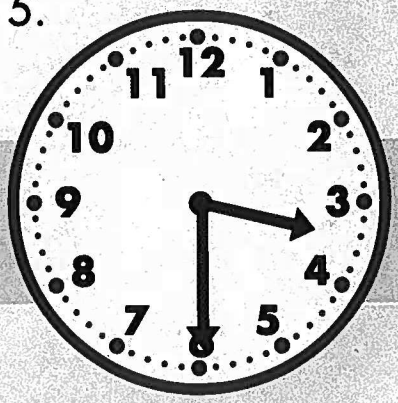

:30

Half past _____

6.

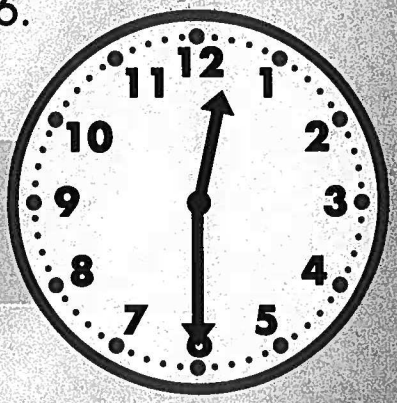

:30

Half past _____

© Disney

Quarter Past

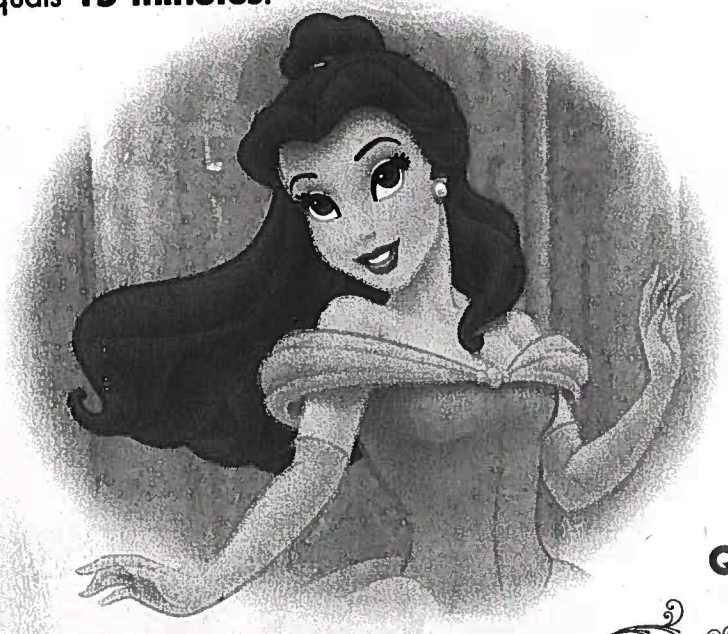

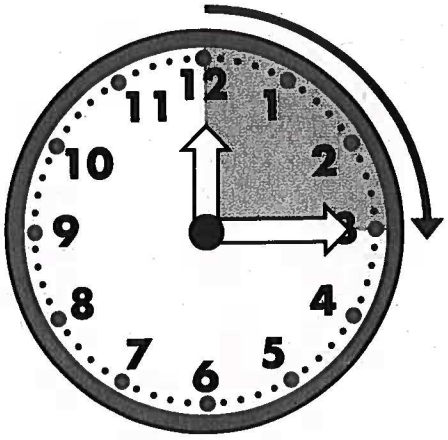

A **quarter past** the hour is when the minute hand is on the 3. A quarter hour equals **15 minutes.**

15 minutes equals a quarter of an hour.

Quarter past 12 or 12:15

Look at the clocks below. Read the **hour** hand first, then read the **minute** hand. Write the correct time.

1.

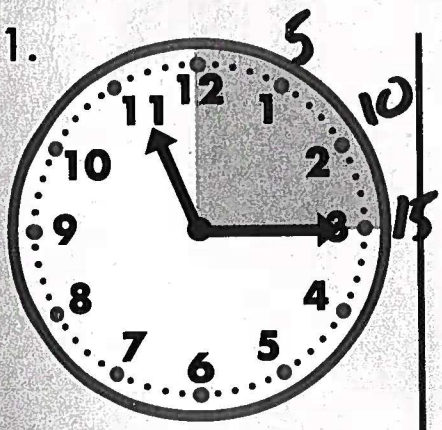

1 : 15

Quarter past 1

2.

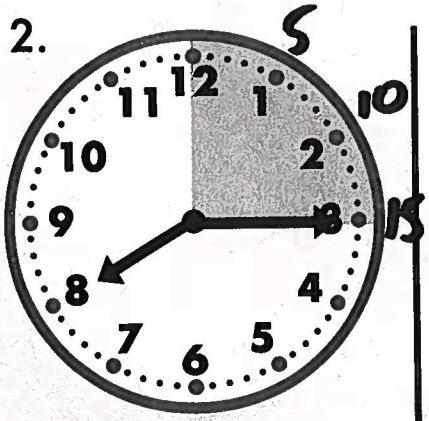

: _____

Quarter past _____

3.

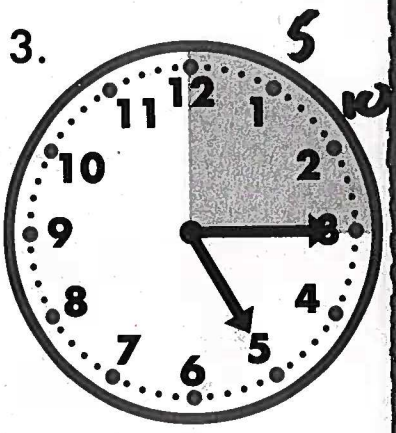

: _____

Quarter past _____

© Disney

Quarter Past

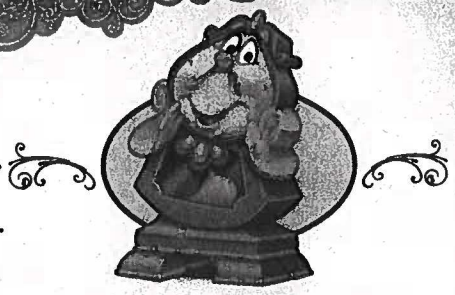

Read the **hour** hand first, and then read the **minute** hand.
Write the time below each clock.

1.

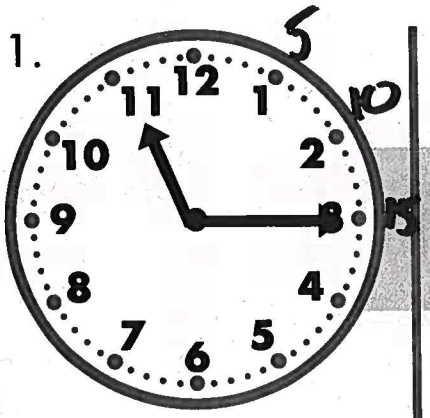

11 :15

Quarter past 11

2.

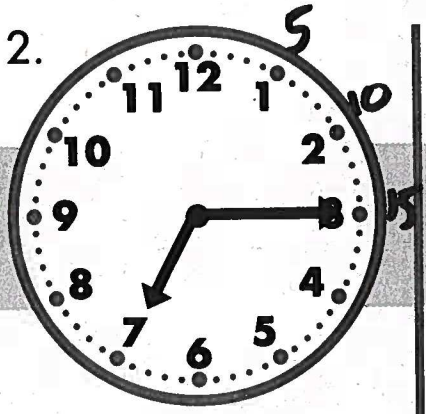

:15

Quarter past_____

3.

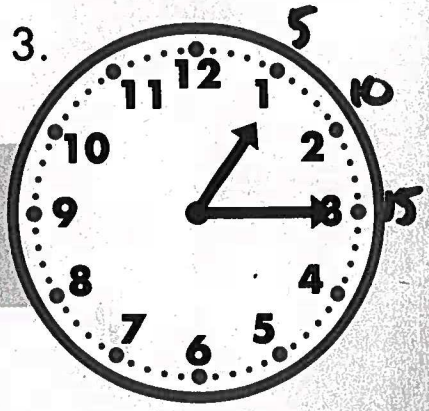

:15

Quarter past_____

4.

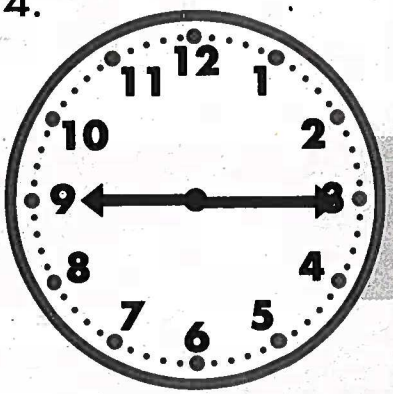

:15

Quarter past_____

5.

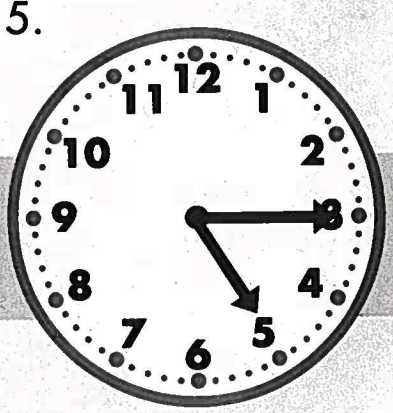

:15

Quarter past_____

6.

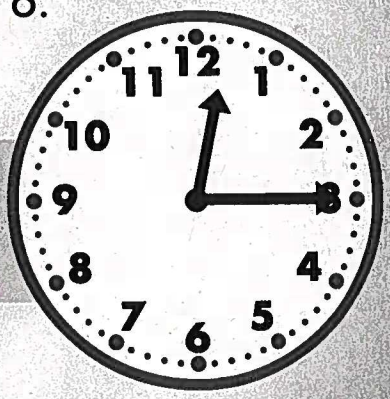

:15

Quarter past_____

© Disney

Name _____

Before and After Noon

a.m. means "before noon." Write **a.m.** after a time to show it is in the first half of the day.
p.m. means "after noon." Write **p.m.** after a time to show it is in the second half of the day.

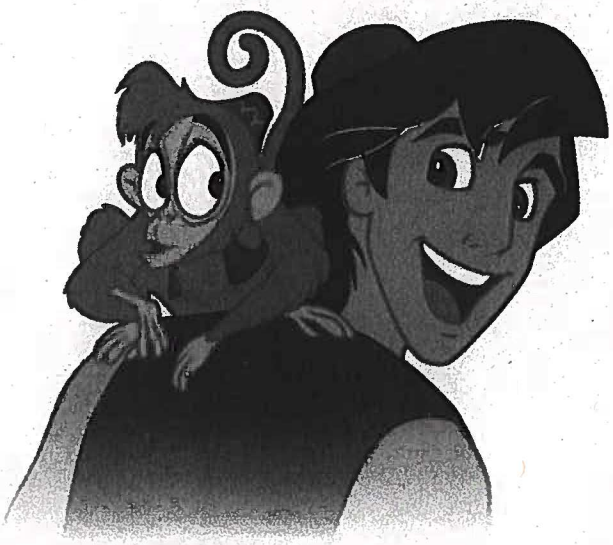

1. Early each day, Aladdin wakes up by 5:30 _____.
2. Most evenings, Aladdin is asleep by 10:00 _____.

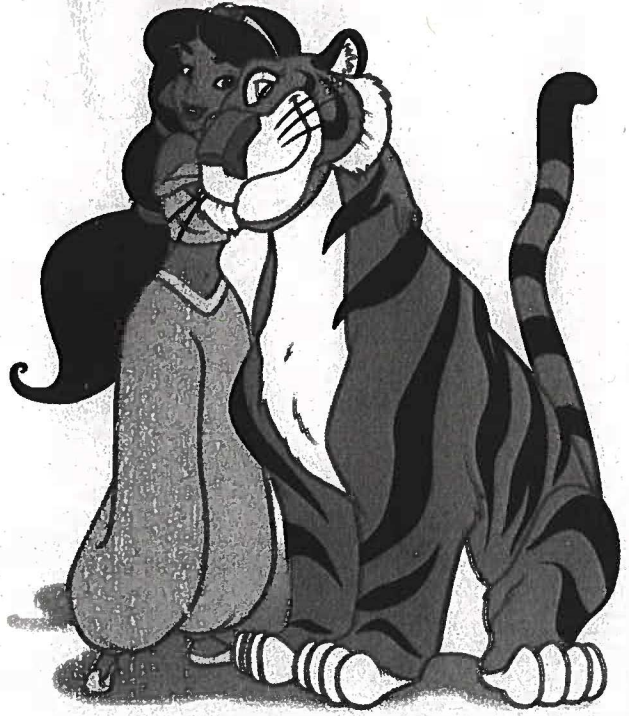

3. Every morning at 9:00 _____, Princess Jasmine brushes the fur of her tiger, Rajah.
4. The monkey Abu ate a banana for breakfast at 8:15 _____.
5. After dinner, Jasmine painted until 8:45 _____.
6. At 10:15 _____, under the moonlight, Jasmine looked out over the city before going to bed.

Name _____

What's the Correct Order?

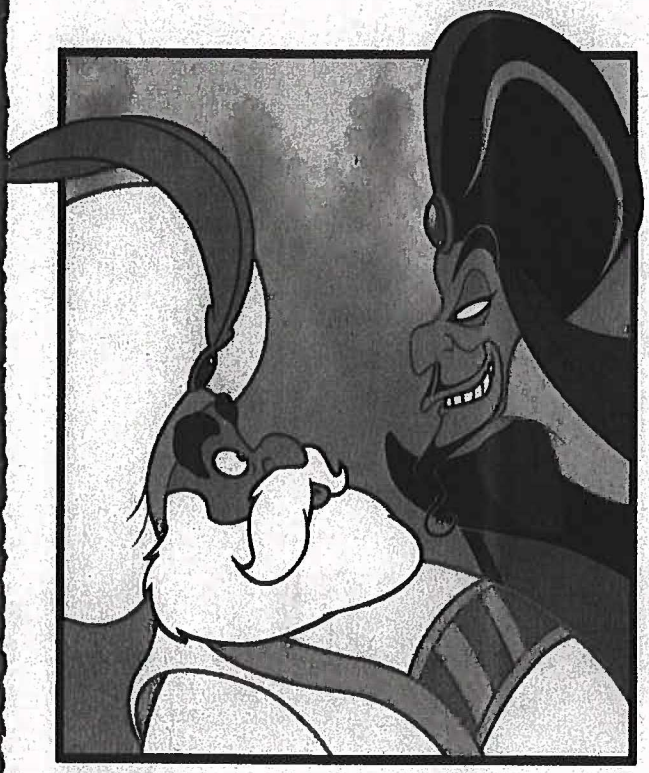

In each part, number the events in the order they happen.

1.

A. _____ At 2:00 P.M., Princess Jasmine decided to slip out of the palace and see the outside world.

B. _____ At 11:15 A.M., Rajah scared away a prince who wanted to marry Jasmine.

C. _____ At 11:20 A.M., the Sultan asked his advisor Jafar to help him find a good husband for Princess Jasmine.

2.

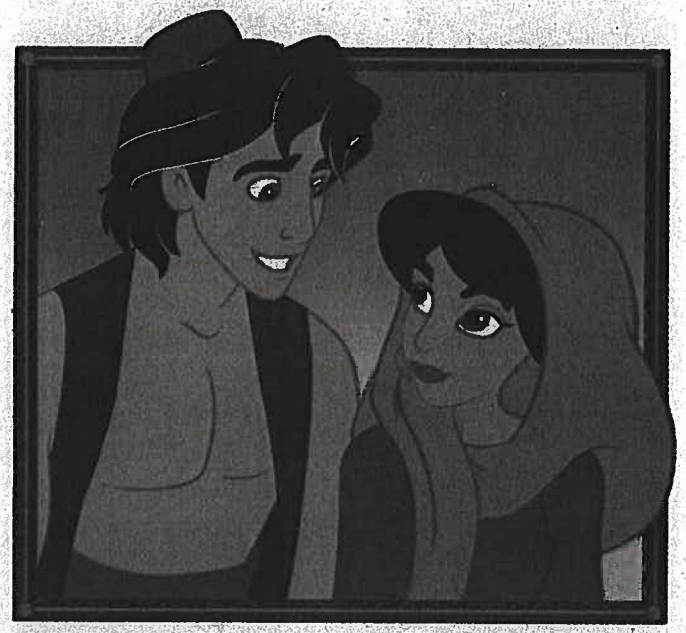

A. _____ Aladdin met Jasmine at 10:00 A.M.

B. _____ At 10:00 P.M., Jafar pretended to be an old thief and talked with Aladdin.

C. _____ Guards from the palace arrested Aladdin at 2:45 P.M.

© Disney/Pixar

Minutes

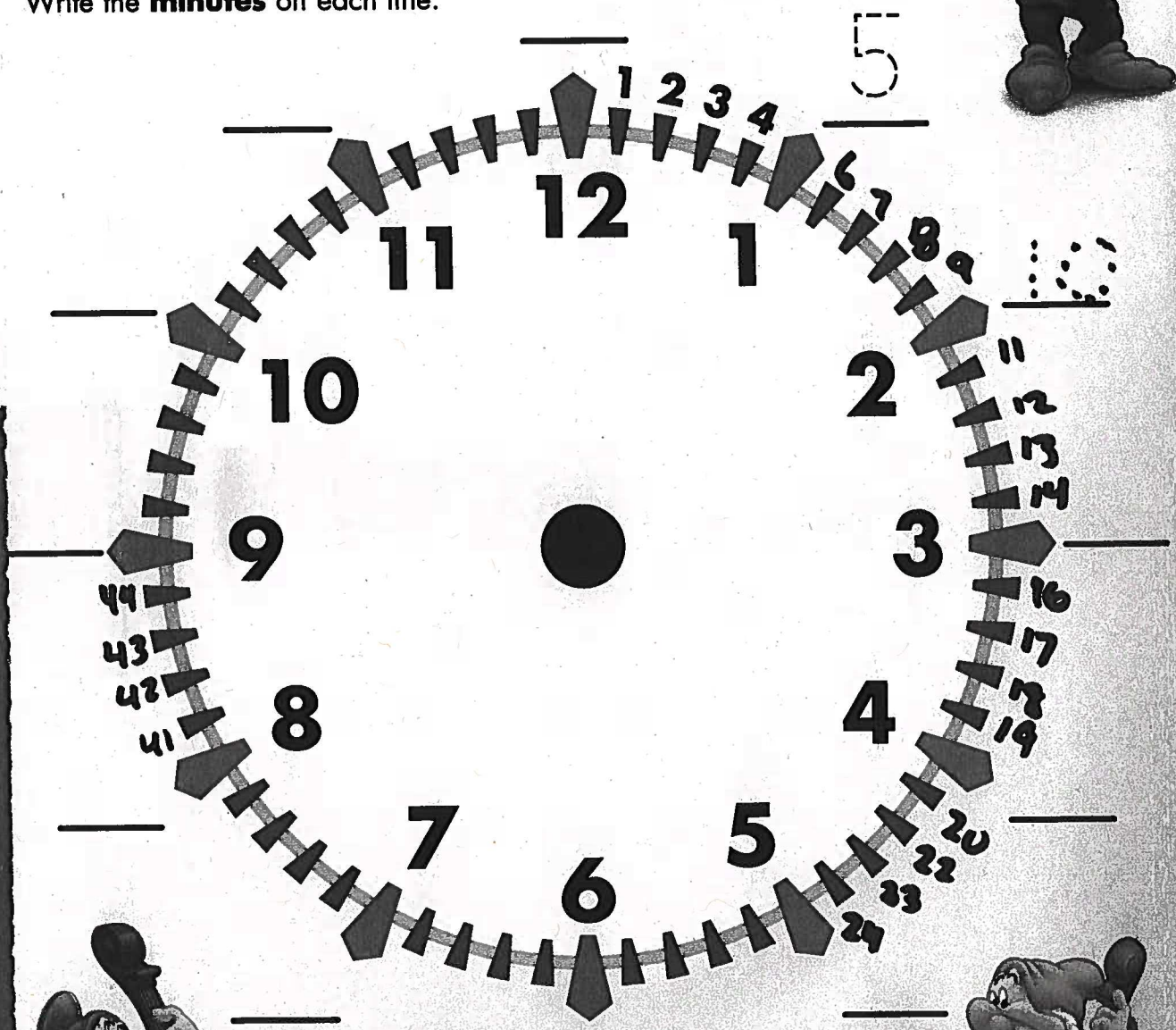

It takes **5 minutes** for the minute hand to move from one number to the next. Begin at the **12** and count by **5**'s. Write the **minutes** on each line.

© Disney

Name _____

Practice Makes Perfect

The bugs in P.T. Flea's circus practice their acts at different times. Read the time for each act. Circle the clock that shows that time.

1.

9:45 A.M.

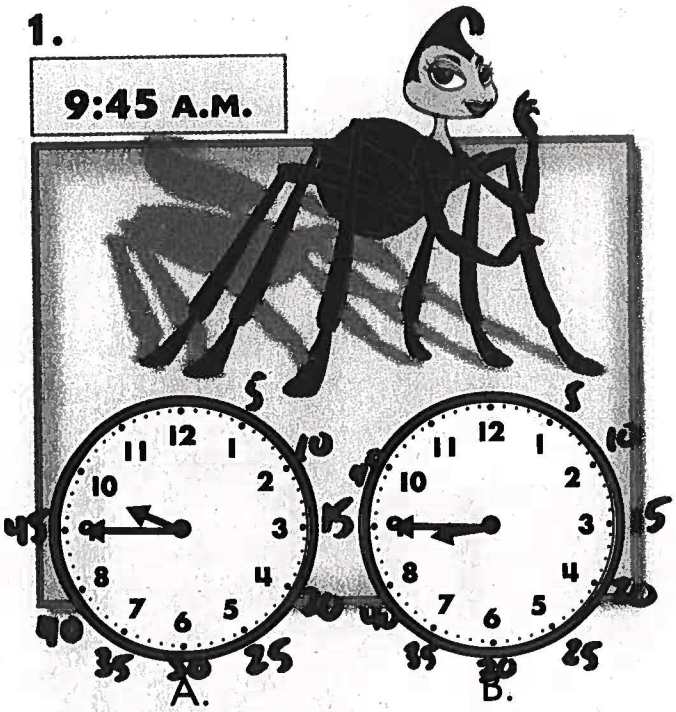

2.

10:20 A.M.

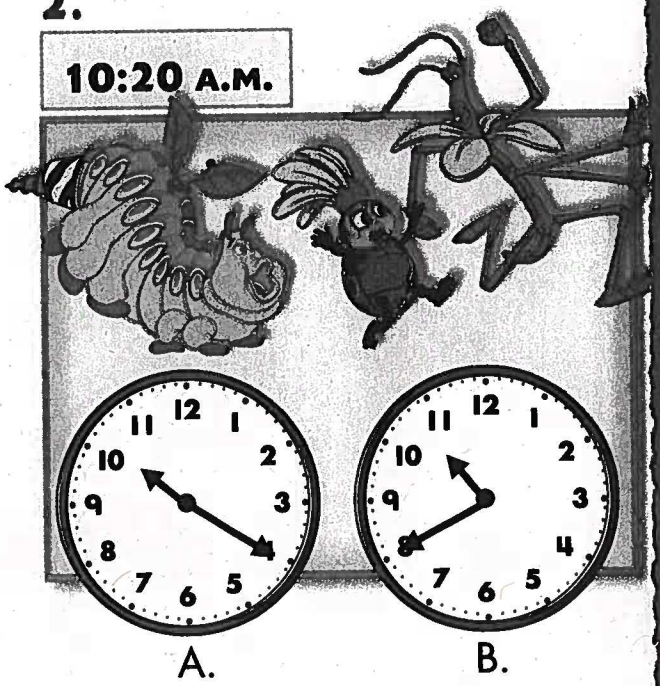

3.

11:50 A.M.

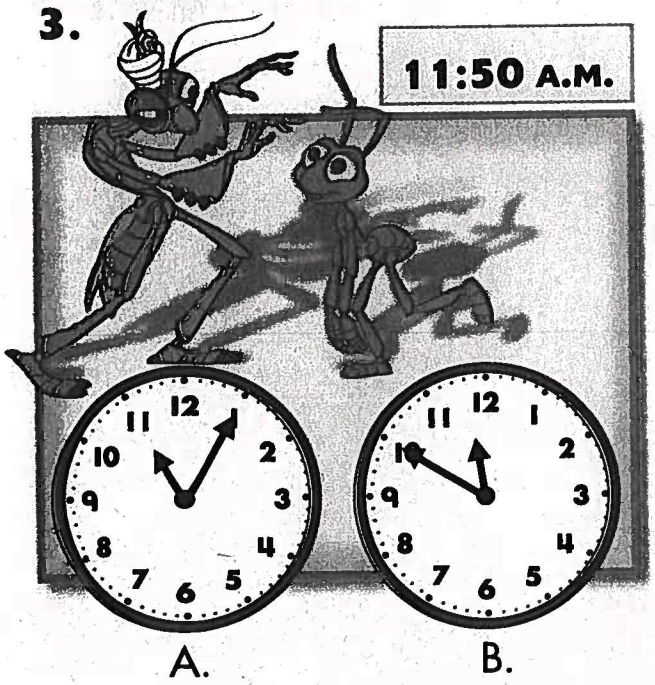

4.

1:05 A.M.

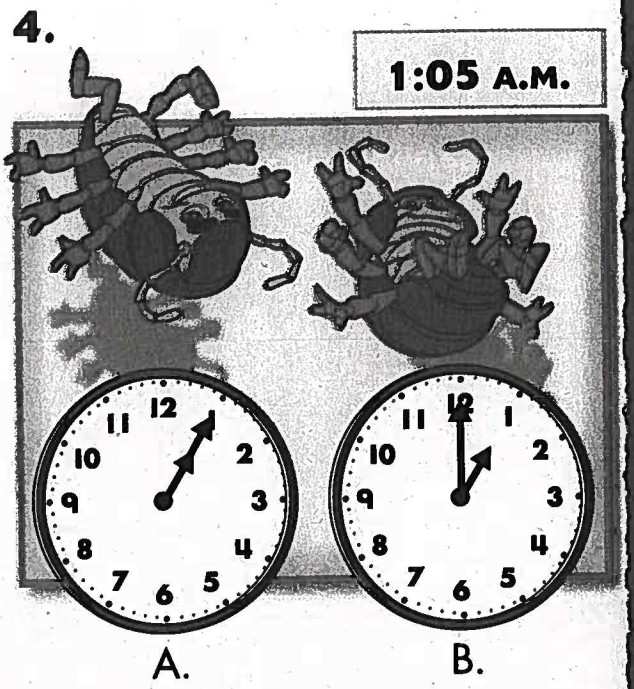

Name _____

It's Showtime, Folks!

Match the clock next to each act with a time on the poster. Write the name of the act on the correct line.

MAGIC

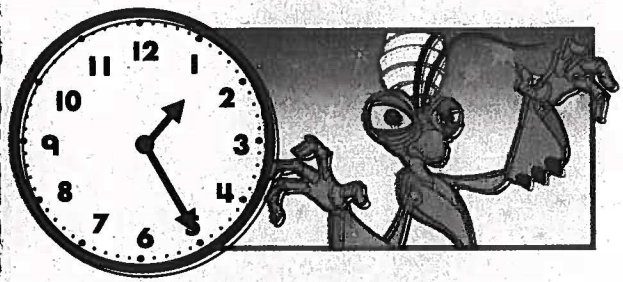

CLOWNS

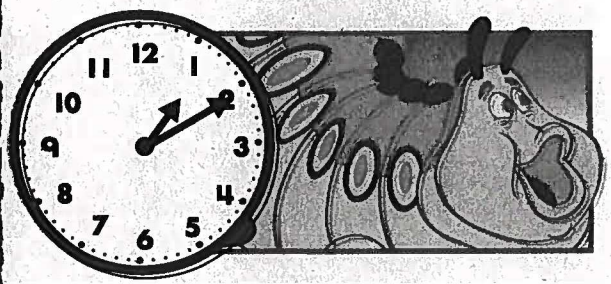

JUGGLING

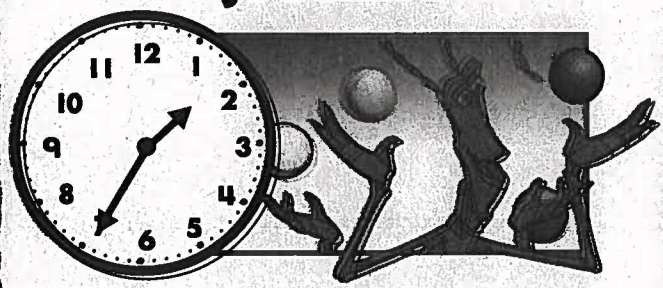

ACROBATS

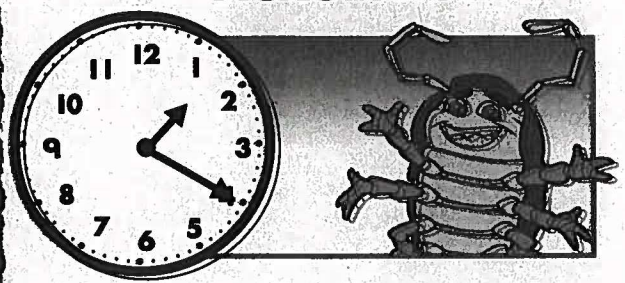

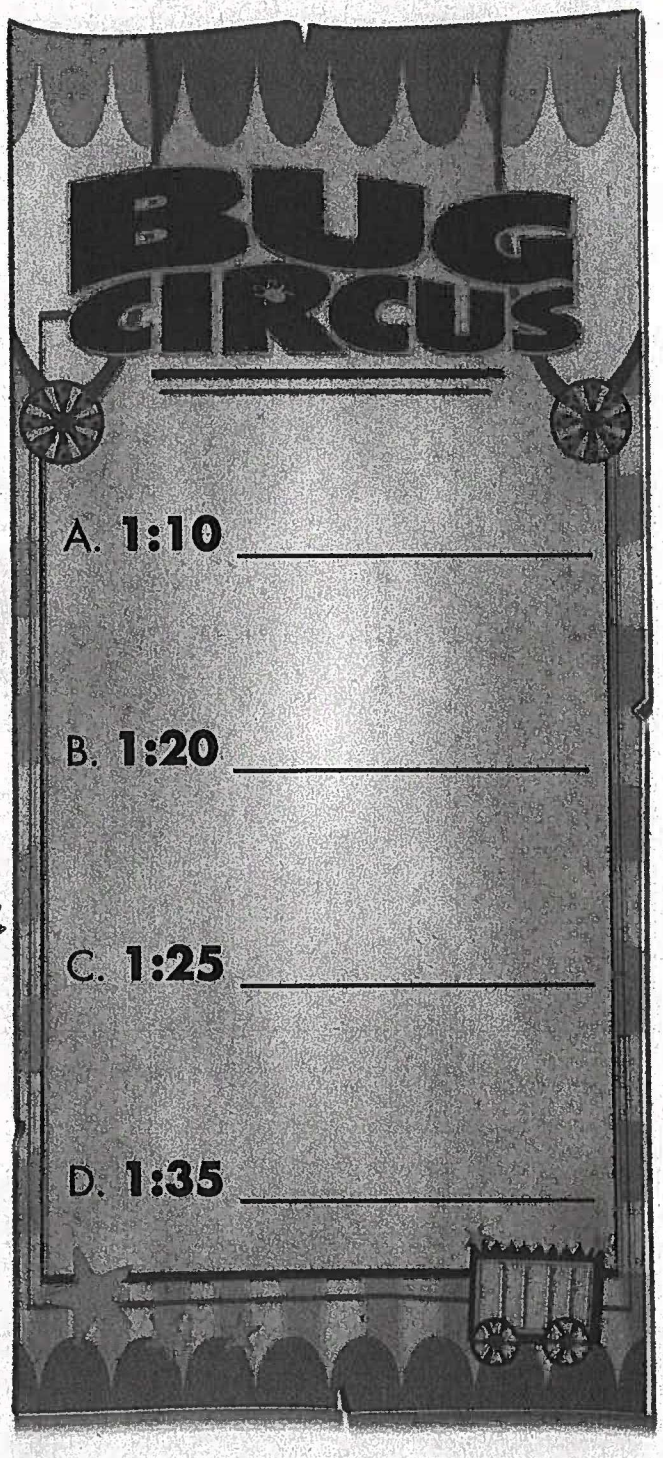

A. **1:10** _____

B. **1:20** _____

C. **1:25** _____

D. **1:35** _____

© Disney/Pixar

Name _____

What a Wonderful Time!

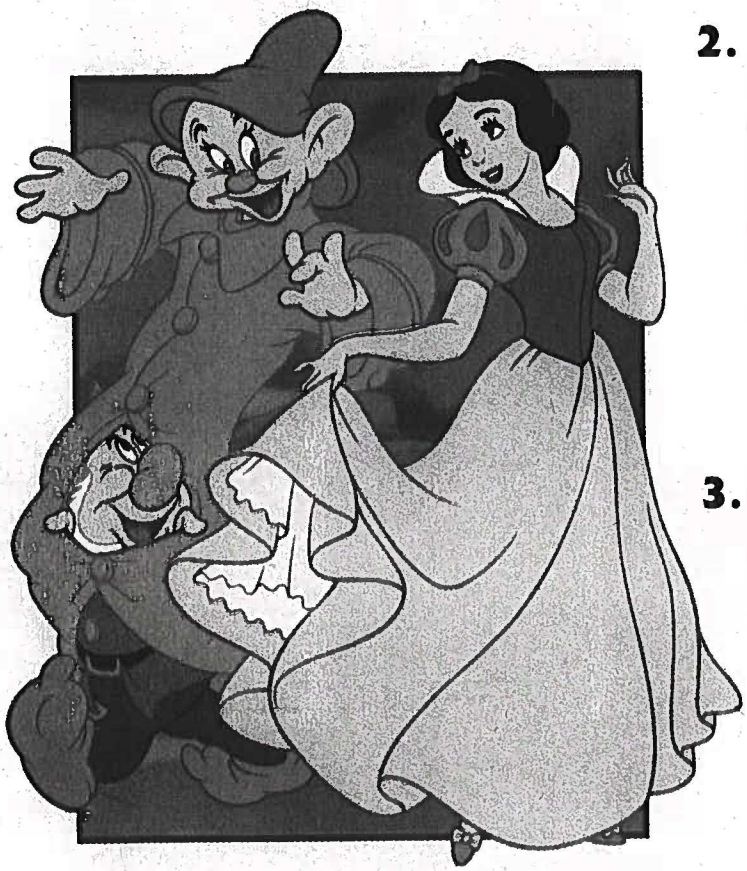

Read about Snow White and the Seven Dwarfs. Draw the minute hands on the clocks to show the beginning time of each activity. The first one has been done for you.

2. Snow White began cleaning and cooking at 5 minutes after 9 o'clock.

9:05

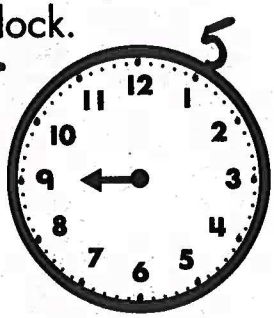

3. The Seven Dwarfs came home for dinner at 25 minutes after 5 o'clock.

5:25

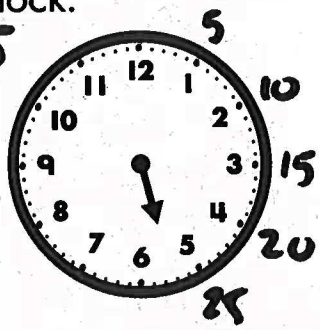

1.

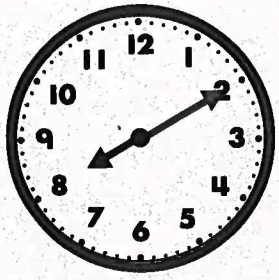

This morning, the Seven Dwarfs went off to work at 10 minutes after 8 o'clock. 8:10

4.

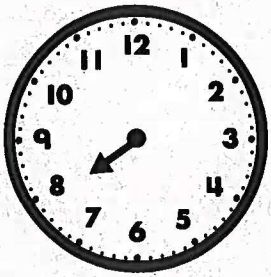

That evening, everyone began singing and dancing at 5 minutes to 8 o'clock. (7:55)

Write the Time

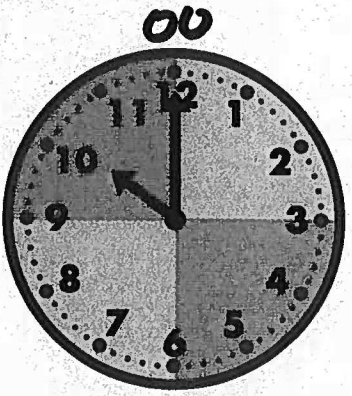

Write the time on the line below each clock.

10:00

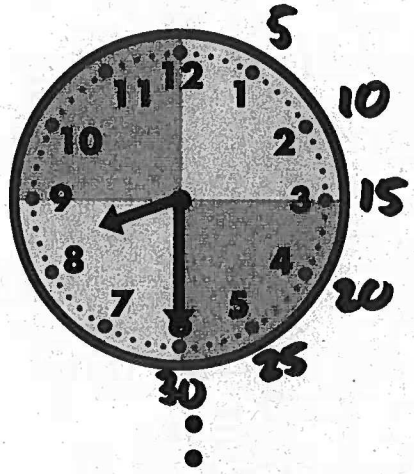

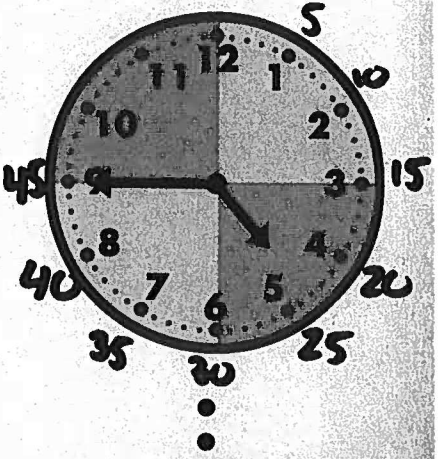

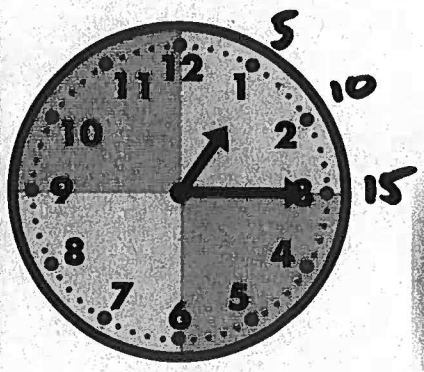

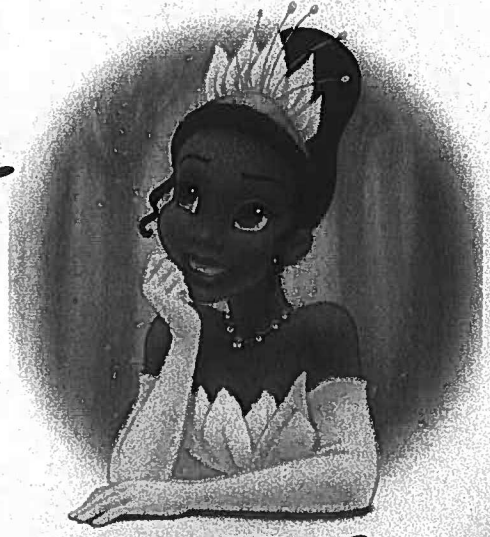

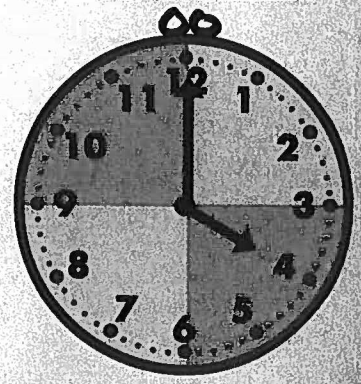

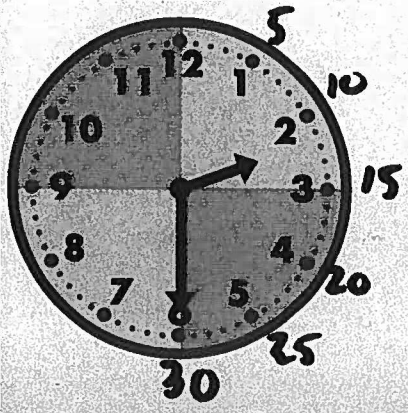

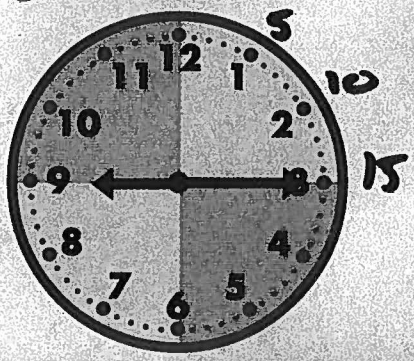

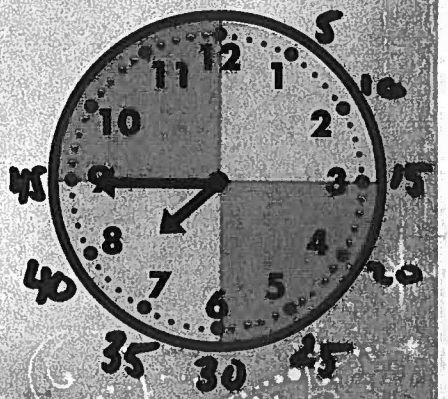

© Disney

Draw the Hands

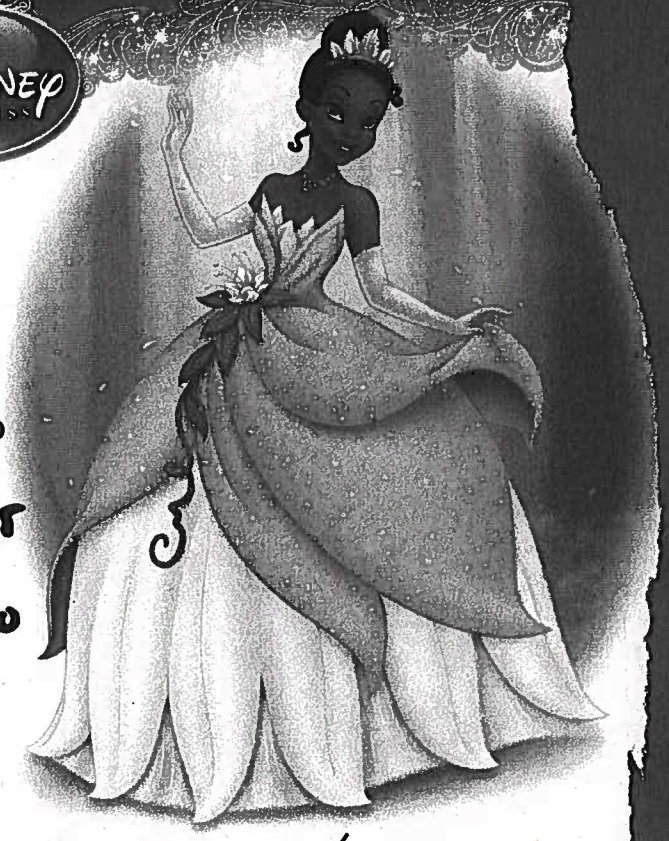

Help Tiana draw the hands on each clock.

1.

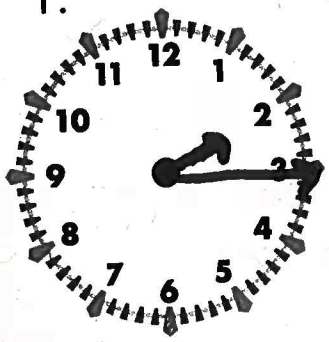

2:15

2.

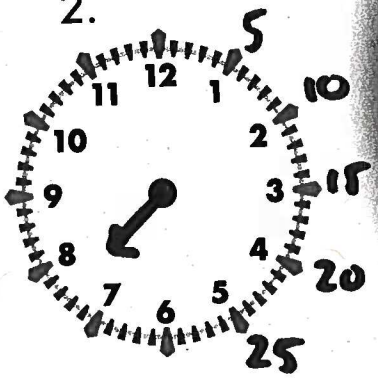

7:25

short hand long hand

3.

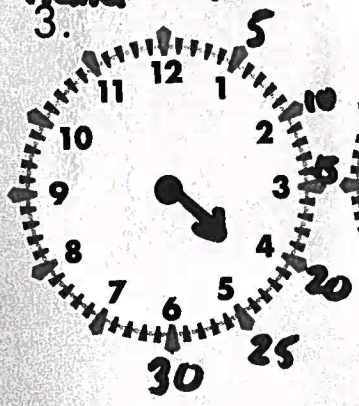

4:30

4.

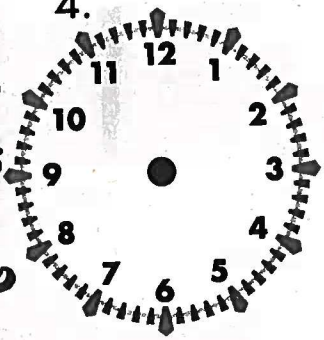

10:00

5.

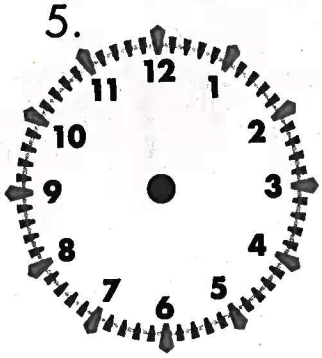

12:05

6.

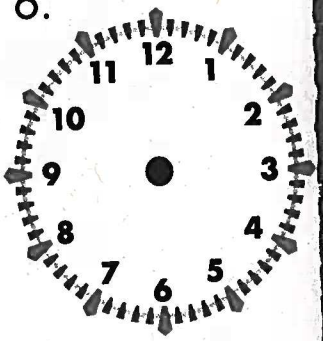

8:50

7.

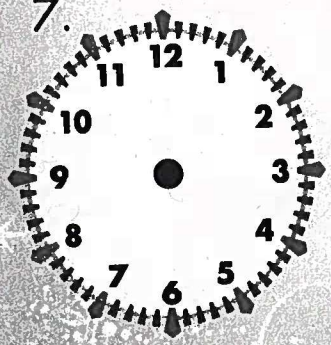

1:45

8.

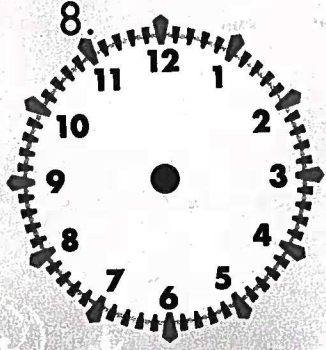

9:35

9.

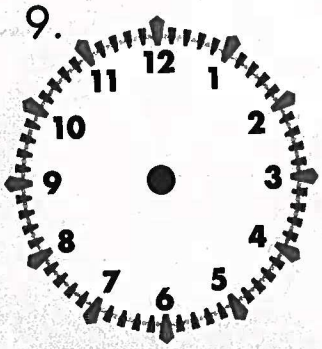

6:15

10.

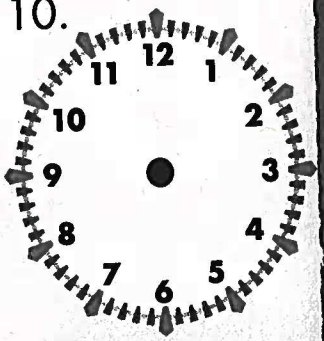

8:45

© Disney

What time is it?

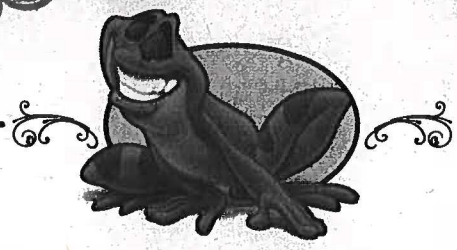

Look at the time on each clock.
Circle the time that matches.

1.

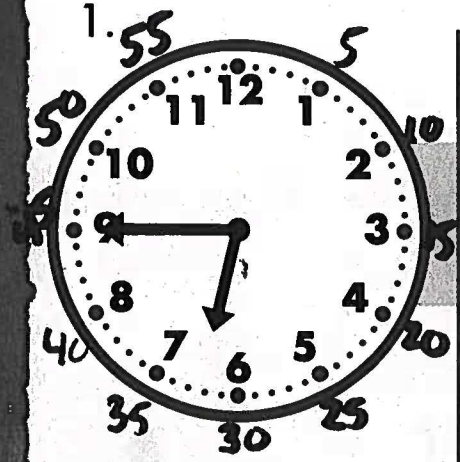

A. 5:15 B. 9:25

C. 9:15 D. 6:45

2.

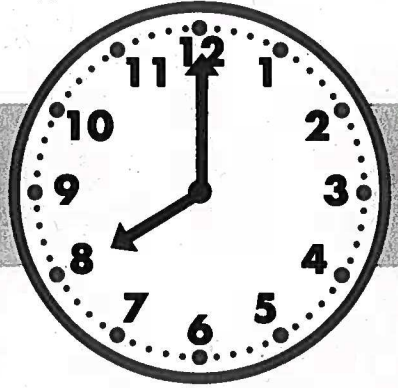

A. 6:20 B. 8:30

C. 8:00 D. 6:30

3.

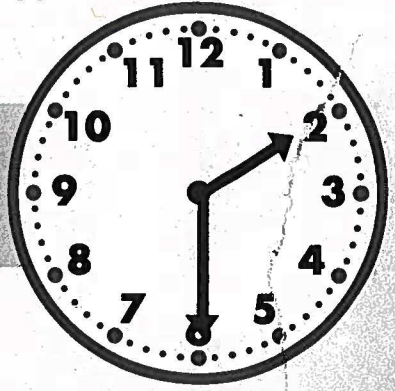

A. 12:10 B. 2:30

C. 2:00 D. 12:00

4.

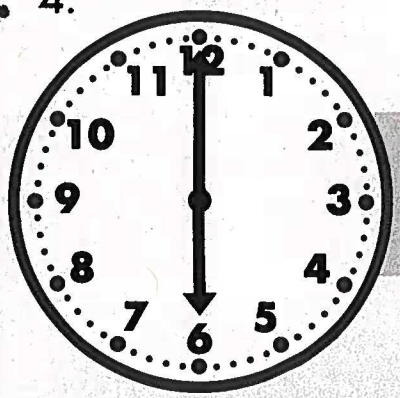

A. 6:00 B. 3:45

C. 3:40 D. 2:15

5.

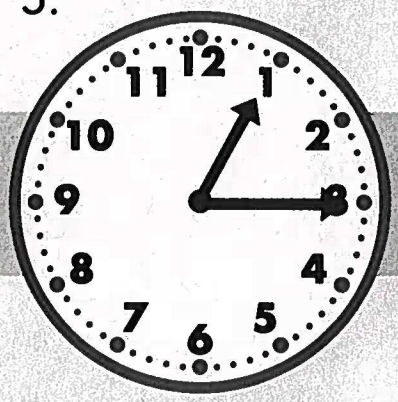

A. 12:15 B. 6:30

C. 6:00 D. 1:15

6.

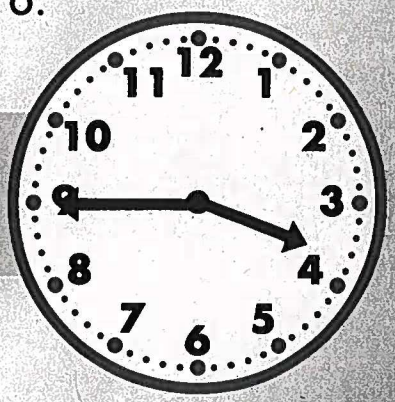

A. 11:00 B. 3:45

C. 1:55 D. 4:05

© Disney

Review

Look at the time on each clock.
Circle the time that matches.

1.

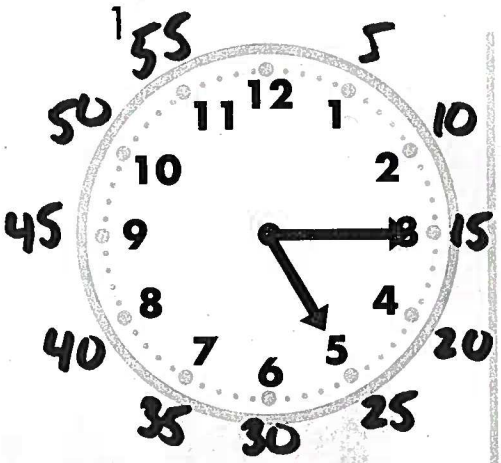

A. 5:15 B. 9:00

C. 7:30 D. 3:45

2.

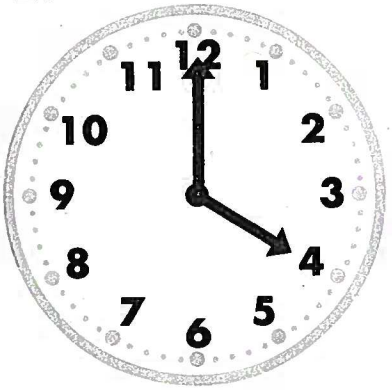

A. 1:45 B. 12:00

C. 4:00 D. 2:30

3.

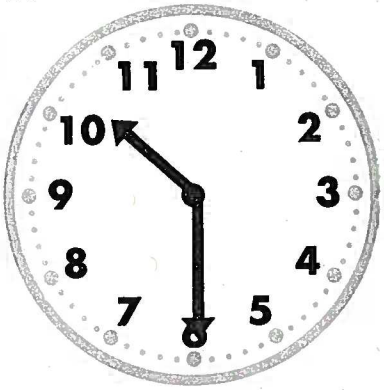

A. 11:30 B. 6:4

C. 10:00 D. 10:

4.

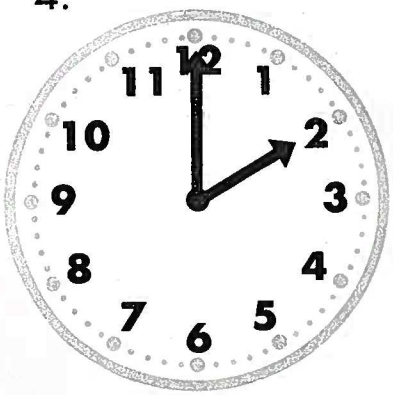

A. 12:10 B. 2:00

C. 4:40 D. 7:15

5.

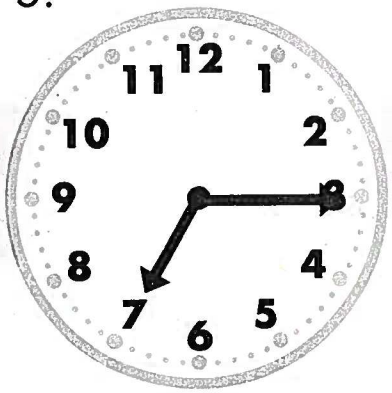

A. 12:05 B. 5:30

C. 3:35 D. 7:15

6.

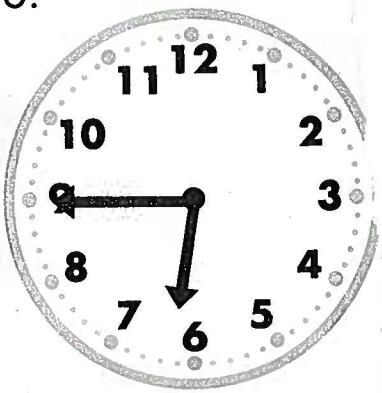

A. 9:25 B. 6:45

C. 6:55 D. 3:15

© Disney

Review

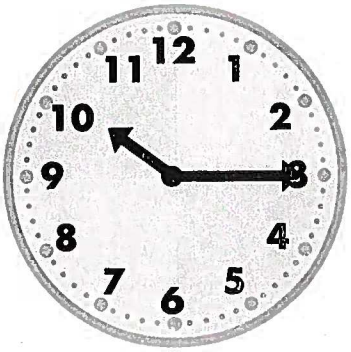

Write the time on the line below each clock.

:

_____

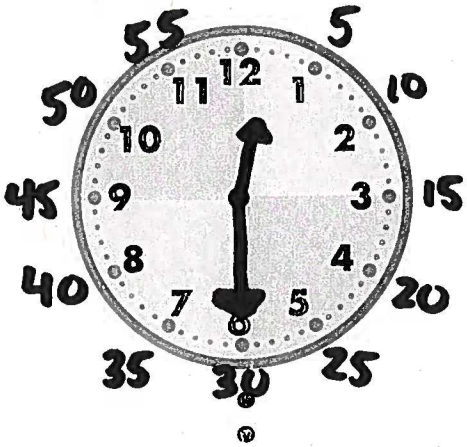

:

_____

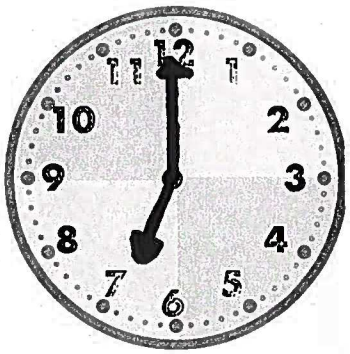

:

_____

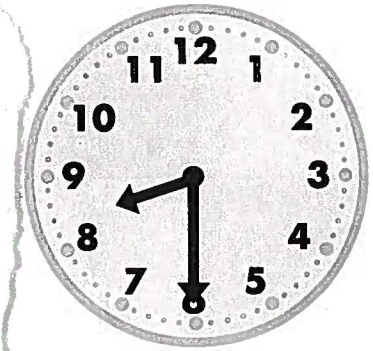

:

_____

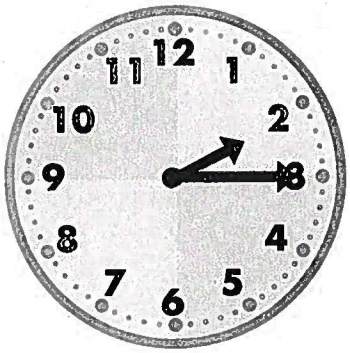

:

_____

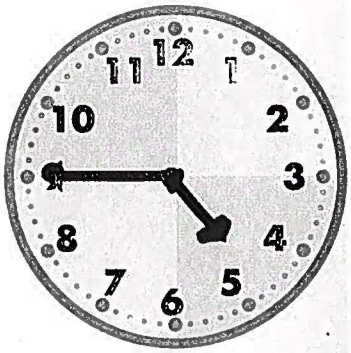

:

_____

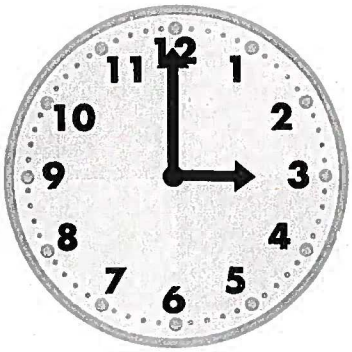

:

_____

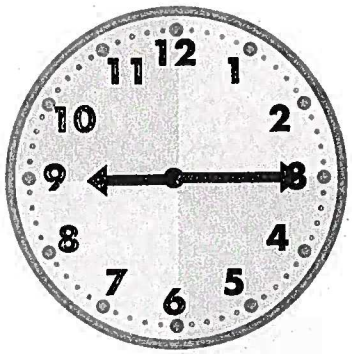

:

_____

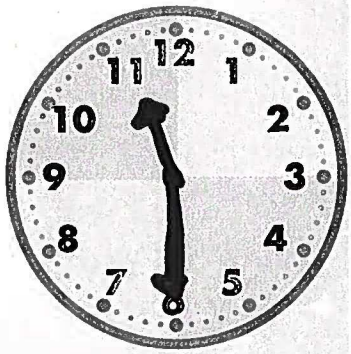

:

_____

© Disney